Aufgabe

Suche die fehlenden Dezimalbrüche.

a) Sprung: + 0,01

……. ……. ……. ……. ……. 6,10 ……. ……. ……. …….

b) Sprung: 0,1

……. ……. ……. ……. ……. 3,23 ……. ……. ……. …….

c) Sprung: + 0,01

……. ……. ……. ……. ……. 10,03 ……. ……. ……. …….

d) Sprung: + 0,001

……. ……. ……. ……. ……. 4,012 ……. ……. ……. …….

e) Sprung: + 0,1

……. ……. ……. ……. ……. 6,53 ……. ……. ……. …….

f) Sprung: + 0,01

……. ……. ……. ……. ……. 1,014 ……. ……. ……. …….

g) Sprung: + 0,1

……. ……. ……. ……. ……. 5,98 ……. ……. ……. …….